Math Mondays! April 7, 2025

Spring Flowers!

Kindergarten – 2nd Grade:
Use the image to answer each question

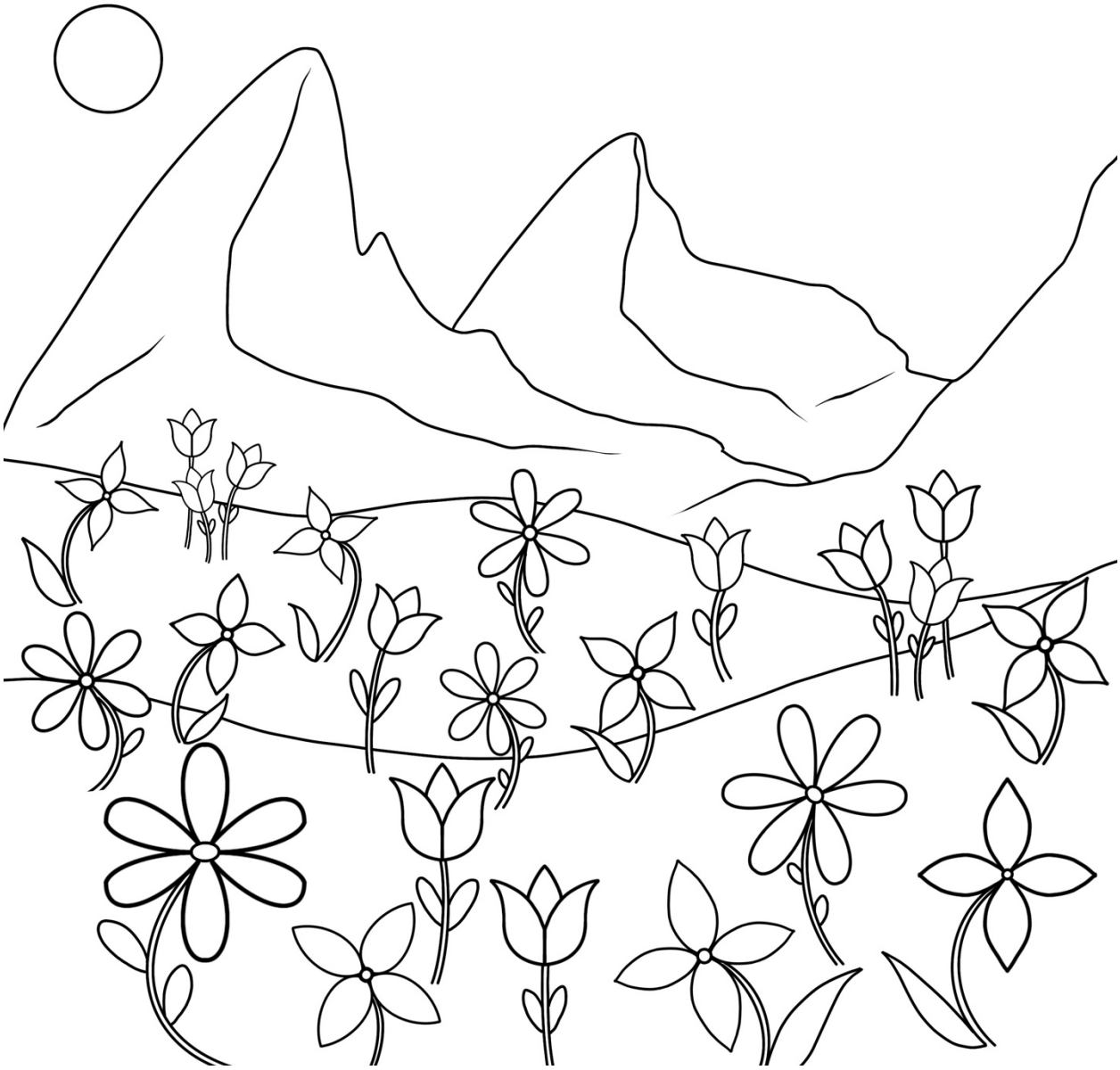

Image 1: Spring Meadow

© 2025 by MPASS Education

1. Complete the table to tell the number of each type of flower.

Type of Flower Based on the Number of Petals	Number in the Image
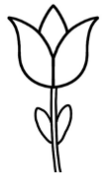 **(3 petals)**	
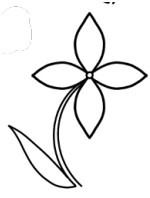 **(4 petals)**	
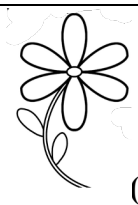 **(6 petals)**	

2. Jason claims that there are half as many flowers with three-petals as there are flowers with six petals. Do you agree with Jason's claim? Use words and numbers to support your answer.

_____

_____

_____

3. How many flowers are in the image altogether? Use words and numbers to support your answer.

_____

_____

_____

© 2025 by MPASS Education